We will learn how to use a matrix to solve a system of equations.

College algebra
Class notes
Matrices and Systems of Equations (section 6.3)

Recall, we solved the system below in a previous section. Here, we learn another method.

$$x + 4y = 14$$
$$5x + 3y = 2$$

Before, we solved this system by the elimination method. The matrix method has similarities and can be thought of as a way to shortcut the writing. This method is extremely useful when the system has lots of equations and variables and so the previous methods are cumbersome. Here is how we will write the matrix that represents this system.

$$\left[\begin{array}{cc|c} 1 & 4 & 14 \\ 5 & 3 & 2 \end{array}\right]$$

The first column are the x coefficients. The second column are the y coefficients. The constants make the third column. The vertical line represents the equal signs.

Terminology:
A rectangular array of numbers is a **matrix**. The plural is **matrices**.

The numbers in a matrix are **entries** or **elements**.

The matrix $\begin{bmatrix} 1 & 4 \\ 5 & 3 \end{bmatrix}$ (from above system) is called a **coefficient matrix**. The matrix above is called an **augmented matrix**.

Rows are horizontal and **columns** are vertical.

A matrix that has m rows and n columns is said to be of **order** m x n (read "m by n").

When a matrix has the same number of rows as columns, it is said to be **square**.

The **main diagonal** starts at the upper left entry and goes down diagonally to the right.

We will start with some basic matrix manipulation and then move on to solving systems of equations using matrices.

expl 1: Determine the order of the matrix.

a.) $\begin{bmatrix} 3 & 45 & -5 & 0 \end{bmatrix}$

order m x n:
count rows, then
columns

b.) $\begin{bmatrix} 2 \\ 7 \\ -2 \\ 6 \end{bmatrix}$

c.) $\begin{bmatrix} 6 & 5 & 4 & 9 \\ -3 & 0 & 2 & 5 \\ 4 & 8 & -3 & 4 \end{bmatrix}$

expl 2: Write the augmented matrix for the system of equations.

a.) $\begin{aligned} 4x + 3y &= 10 \\ 2x - 5y &= 15 \end{aligned}$

Here, we are finding
the intersection of
two lines.

b.) $\begin{aligned} 5x + 6y - \ \ 3z &= 12 \\ 2x \qquad + \ \ z &= 5 \\ -2y + 4z &= -16 \end{aligned}$

What does an
equation in 3
variables represent?

expl 3: This augmented matrix is in row-echelon form. Write the system of equations that corresponds to it.

$\left[\begin{array}{cc|c} 1 & 3 & -8 \\ 0 & 1 & 4 \end{array}\right]$

Go further and
find x and y.

To solve a system of equations, we will write and then solve the augmented matrix by either the **Gaussian elimination method** or the **Gauss-Jordan elimination method**. The difference is simply where you choose to stop and revert back to the equations to decipher the solution.

Think back to how you solved this system with the elimination method. What would have been "legal" to do to the equations? We will perform matrix operations in much the same manner. The operations that we are allowed to do are called **row-equivalent operations** and are described below. The point is to transform the matrix into **row-echelon form** or, more preferably, **reduced row-echelon form**. These are described below.

Row-Equivalent Operations (things you are allowed to do to the matrix):

1. Interchange any two rows.
2. Multiply each entry in a row by the same non-zero constant.
3. Add a non-zero multiple of a row to another row, replacing that row.

Row-Echelon Form (when you stop and read the solution to the system):

1. If a row does not consist entirely of 0's, then the first non-zero entry in the row is a 1 (called a **leading 1**).
2. For any two successive non-zero rows, the leading 1 in the lower row is farther to the right than the leading 1 in the higher row.
3. All the rows consisting entirely of 0's are at the bottom of the matrix.

If the following condition is also met, the matrix is said to be in **reduced row-echelon form**.

4. Each column that contains a leading 1 has 0's everywhere else.

Try to follow the following completed example on the next page. We will solve the system $\begin{aligned} x+4y&=14 \\ 5x+3y&=2 \end{aligned}$ by using the augmented matrix $\left[\begin{array}{cc|c} 1 & 4 & 14 \\ 5 & 3 & 2 \end{array}\right]$.

So we start with our matrix $\left[\begin{array}{cc|c} 1 & 4 & 14 \\ 5 & 3 & 2 \end{array}\right]$. Remember that the first column are the coefficients of the x terms and the second column are the coefficients of the y terms.

$$\left[\begin{array}{cc|c} 1 & 4 & 14 \\ 5 & 3 & 2 \end{array}\right] \xrightarrow{-5R_1 + R_2 \rightarrow R_2} \left[\begin{array}{cc|c} 1 & 4 & 14 \\ 0 & -17 & -68 \end{array}\right] \xrightarrow{(-1/17)R_2 \rightarrow R_2} \left[\begin{array}{cc|c} 1 & 4 & 14 \\ 0 & 1 & 4 \end{array}\right]$$

$$\xrightarrow{-4R_2 + R_1 \rightarrow R_1} \left[\begin{array}{cc|c} 1 & 0 & -2 \\ 0 & 1 & 4 \end{array}\right]$$

1. Get 0 below the 1 in the first column.

2. Get all 1's on the main diagonal.

3. Get 0's above and below the 1's.

4. Read the solution.
$1x + 0y = -2$
$0x + 1y = 4$

What are x and y?

We want all 1's along the main diagonal and 0's elsewhere.

Gaussian elimination versus Gauss-Jordan elimination:
If we stop with the matrix in row-echelon form, the third matrix in the sequence above, we have used Gaussian elimination. If we continue, as we did, to write the matrix in reduced row-echelon form, we are using Gauss-Jordan elimination. I prefer to go all the way but you do not have to.

expl 4: Solve the system using an augmented matrix. Do it by hand. We will learn later how to do this on the calculator.

$$\begin{aligned} 3x + 6y &= -15 \\ -5x + 2y &= 49 \end{aligned}$$

Using the Calculator:

We need to enter the augmented matrix into the calculator and then tell it to perform RREF (reduced row-echelon form) on the matrix. Follow the steps below to do the next example.

1. Enter the **MATRIX** menu. It is the **2nd** function of the **x^{-1}** button. Arrow over to **EDIT**.
2. Select **[A]** and press **ENTER**. You will then enter the order of the matrix, rows x columns.
3. Fill in the matrix with its entries.
4. Quit out to the home screen and re-enter the **MATRIX** menu. This time arrow over to **MATH**. Select **B: rref(**. This is at the bottom of the list under the numbered items.
5. Re-enter the **MATRIX** menu and select **[A]** from the **NAMES** list.
6. Your home screen should now read **rref([A]**. Press **ENTER** and it will output the solved matrix.

expl 5: Solve the system using an augmented matrix. Use the calculator.

$$\begin{aligned} 3x + 2y + 2z &= 3 \\ x + 2y - z &= 5 \\ 2x - 4y + z &= 0 \end{aligned}$$

Matrices with an Infinite Number of Solutions or No Solutions:

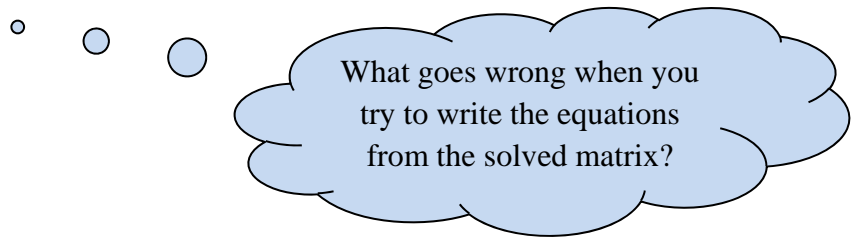

expl 6: Solve the system using an augmented matrix. Use the calculator.

$$\begin{aligned} -2x + 6y &= 4 \\ 3x - 9y &= -6 \end{aligned}$$

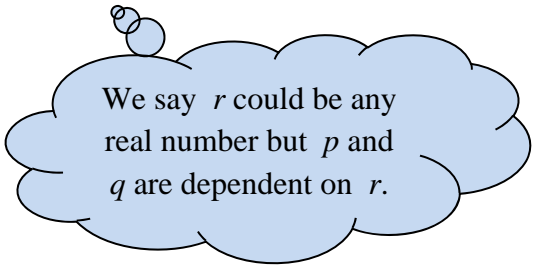

expl 7: We will complete this example as a guided example.

$$\begin{aligned} p + q + r &= 1 \\ p + 2q + 3r &= 4 \\ 4p + 5q + 6r &= 7 \end{aligned}$$

a.) Solve the system using an augmented matrix. Use the calculator. Write down the output matrix here.

b.) Notice we got a row of 0's. Write this row in terms of the variables. Is it true for all values of the variables or none? So do we have an infinite number of solutions or no solutions?

c.) The other two rows will give us our solution. Write them in equation form.

d.) Solve these equations for q and p. Write the solution in the form (p, q, r) where you substitute your newly obtained expressions for q and p.

expl 8: Suppose you solved a system and the following is the reduced row-echelon form. Write the solution in ordered triplet form.

$$\left[\begin{array}{ccc|c} 3 & -4 & -1 & 6 \\ 0 & 5 & 5 & -15 \\ 0 & 0 & 0 & 0 \end{array}\right]$$

Use x, y, and z. Solve the second equation for y. Then use that and the first equation to find x in terms of z.

expl 9: The Coopers pay their babysitter \$8 per hour before 11 p.m. and \$9.50 per hour after 11 p.m. One evening they went out for 6 hours and paid the sitter \$50.25. What time did they come home?